NAME _____ DATE _____

ADDITION WORD PROBLEMS

Questions based on thinking and understanding.

1) A packet of 7 pens contains some red pens and 4 blue pens?

a) Draw a picture to help you solve the problem.

Total pens (7)

Blue pens ( )	Red pens ( )

7 – __ = __

b)

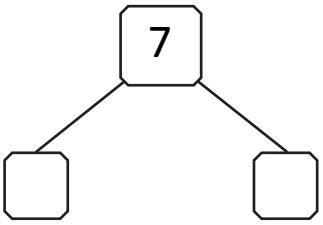

Draw a complete number bond that goes with this story.

c) Write an addition sentence to match the story.

__ + __ = 7

---

2) Among 10 T V's the shopkeeper sold some T V's and the remaining T V's are 8?

a) Draw a picture to help you solve the problem.

Total T V (10)

T V ( )	T V ( )

10 – __ = __

b)

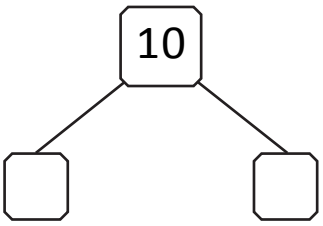

Draw a complete number bond that goes with this story.

c) Write an addition sentence to match the story.

__ + __ = 10

edubuzzkids.com © 2013. All Rights Reserved.